Name_____ Date_____

Lesson 19.1

	Figure	Number of Line Segments	Number of Angles	Number of Right Angles
18.	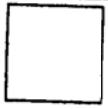			
19.	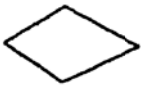			
20.	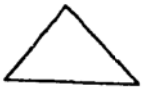			
21.	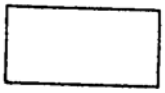			
22.	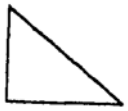			
23.	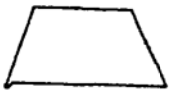			